Addizioni sulla linea dei numeri

- Disegna i salti delle addizioni sulla linea dei numeri e scrivi il risultato.

$6+4=....$

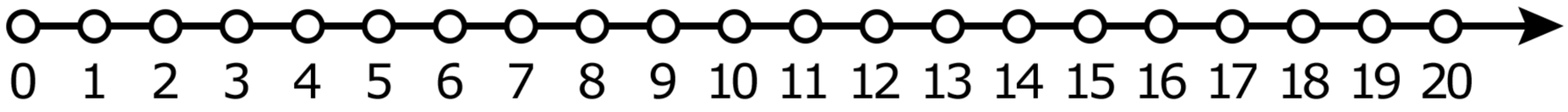

$7+6=....$

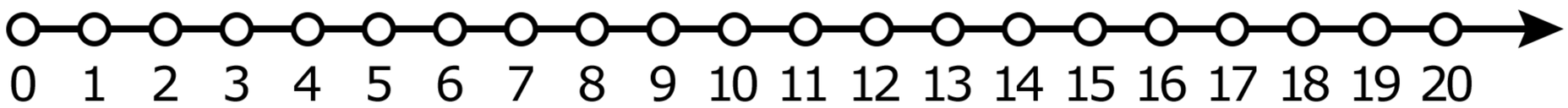

$6+9=....$

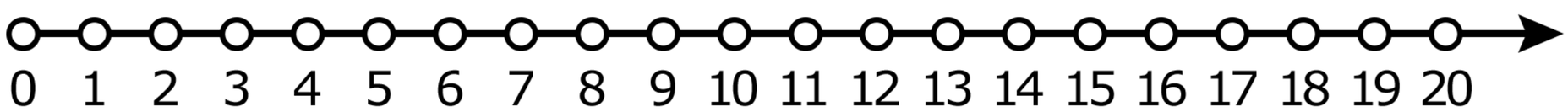

$13+4=....$

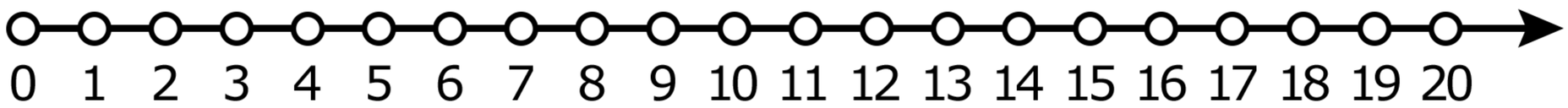

$11+7=....$

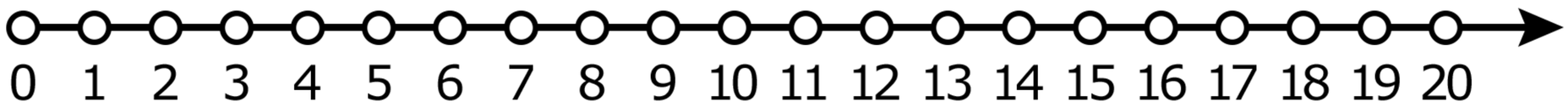

$10+5=....$

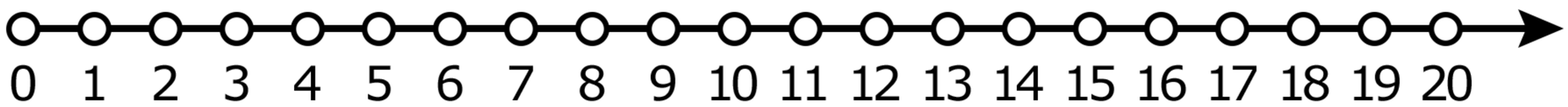

$12+6=....$

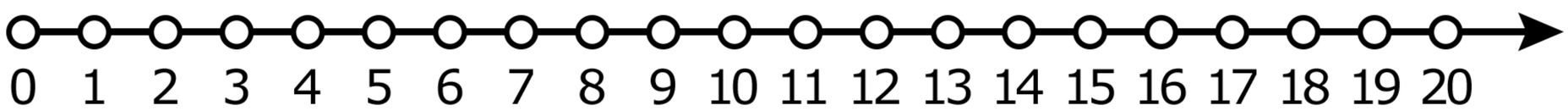

$9+8=....$

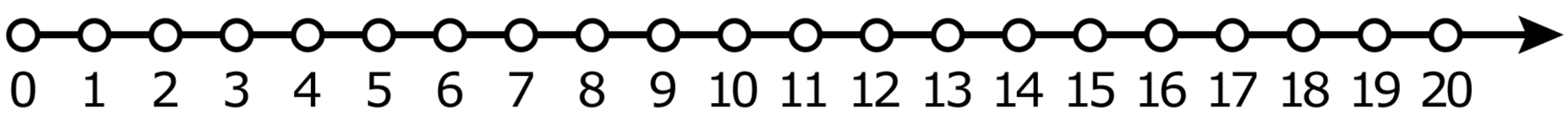

© Pianetabambini.it

Addizioni sulla linea dei numeri

- Disegna i salti delle addizioni sulla linea dei numeri e scrivi il risultato.

7 + 9 = ...

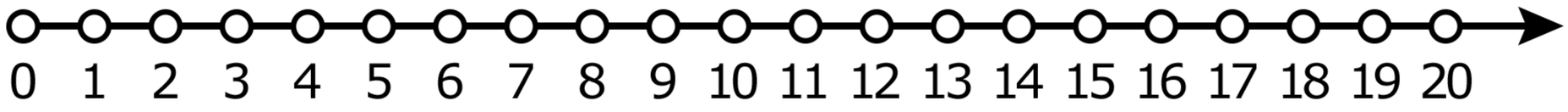

13 + 5 = ...

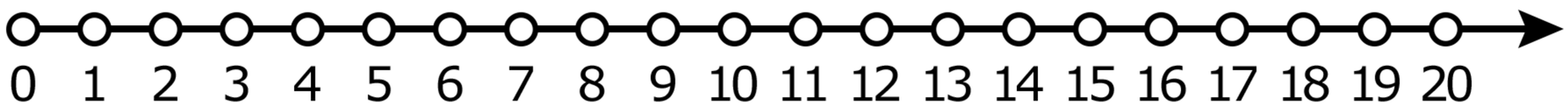

16 + 3 = ...

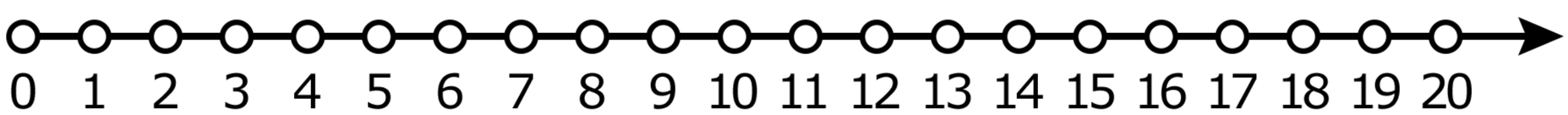

12 + 5 = ...

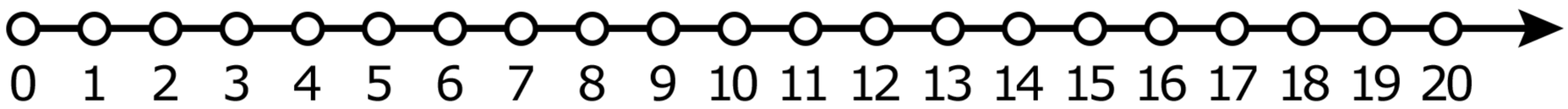

14 + 5 = ...

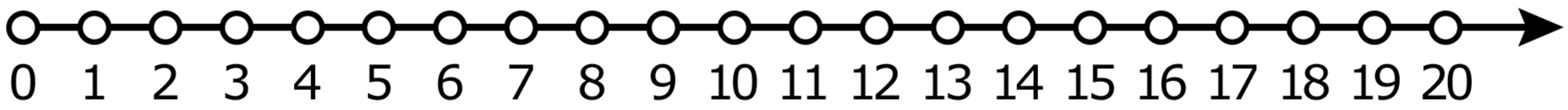

15 + 5 = ...

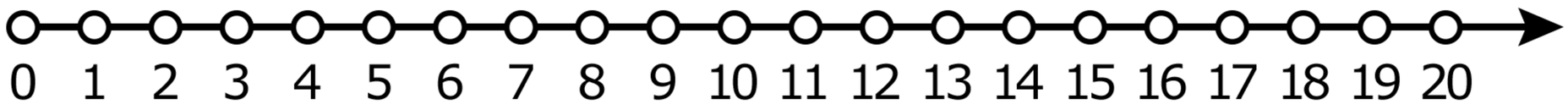

12 + 8 = ...

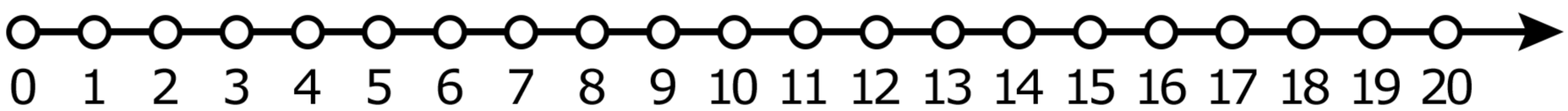

17 + 2 = ...

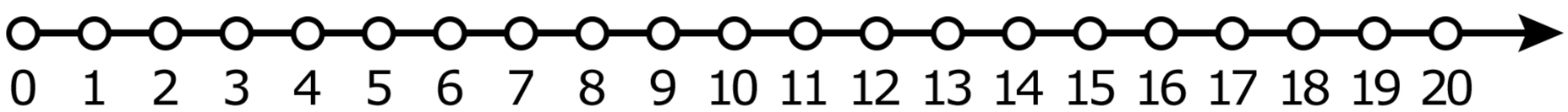

© Pianetabambini.it

Addizioni sulla linea dei numeri

- Conta i salti sulla linea dei numeri e scrivi le addizioni.

.... + ... = ...

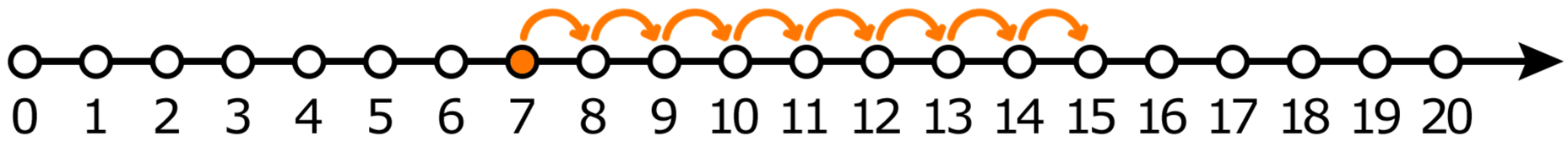

.... + ... = ...

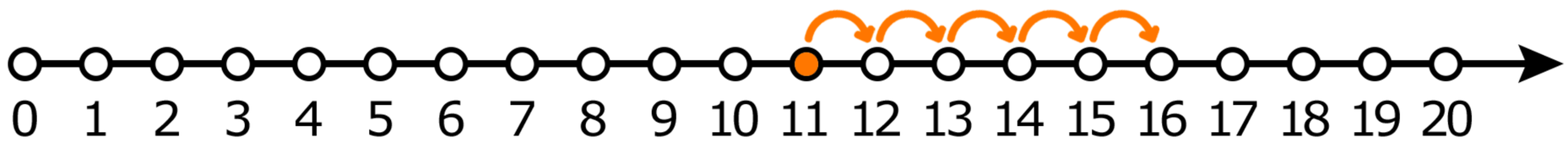

.... + ... = ...

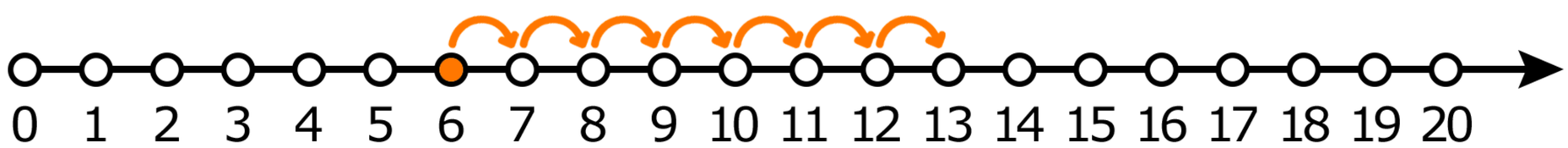

.... + ... = ...

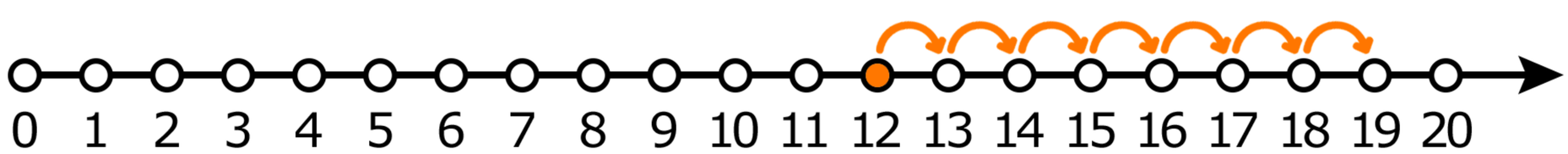

.... + ... = ...

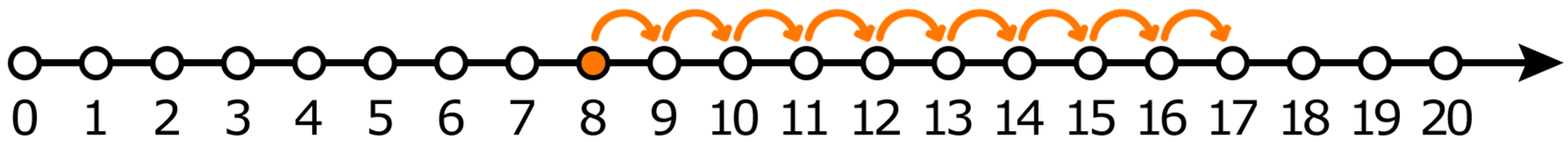

.... + ... = ...

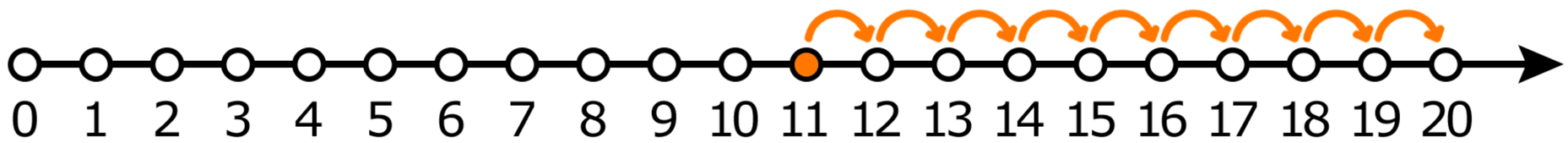

.... + ... = ...

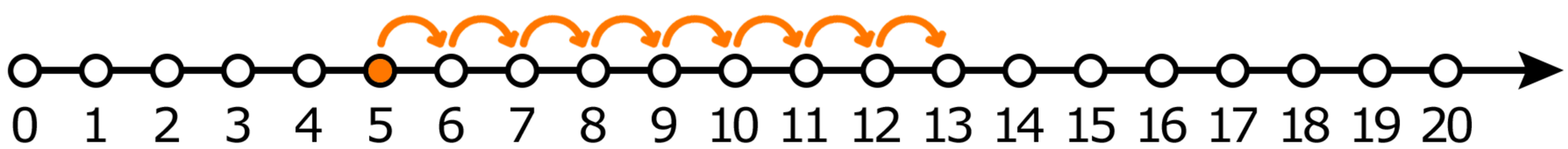

.... + ... = ...

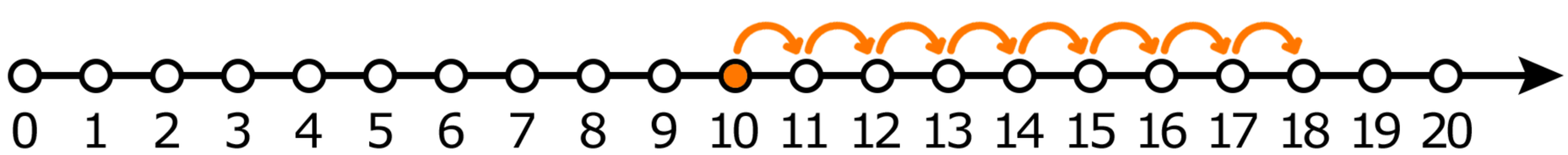

© Pianetabambini.it