Il doppio

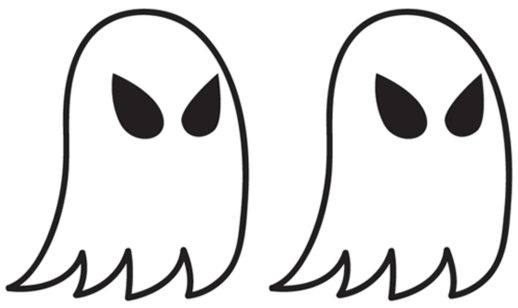

- Disegna il doppio di ogni gruppo e completa.

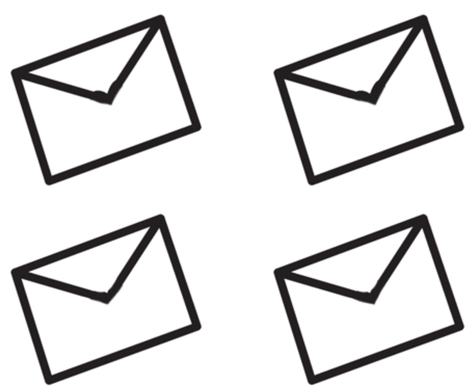

x 2 →

.... x .... = ...

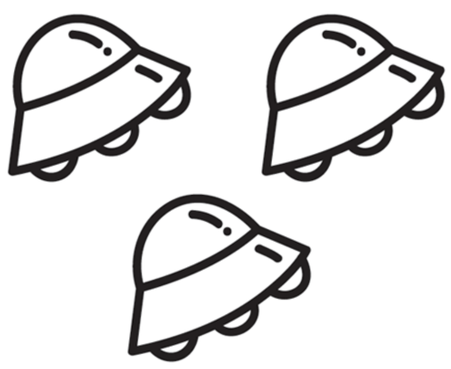

x 2 →

.... x .... = ...

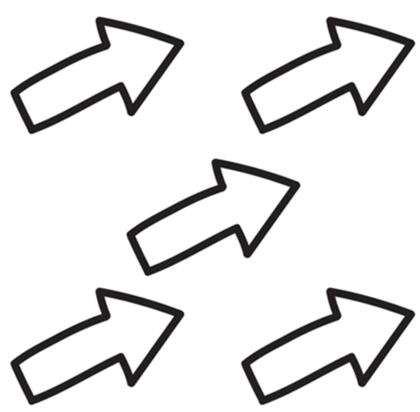

x 2 →

.... x .... = ...

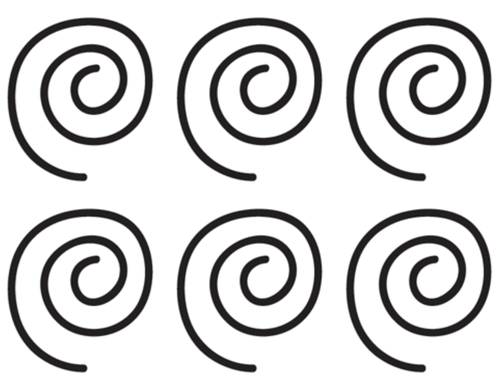

x 2 →

.... x .... = ...

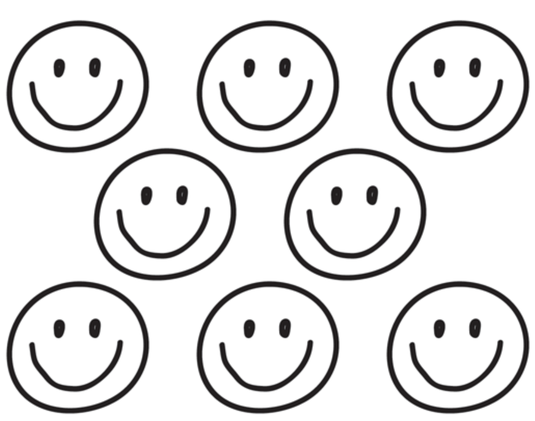

x 2 →

.... x .... = ...

x 2 →

.... x .... = ...

© Pianetabambini.it

Il triplo

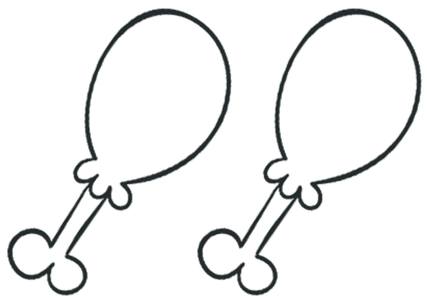

- Disegna il triplo di ogni gruppo e completa.

x 3 →

.... x .... = ...

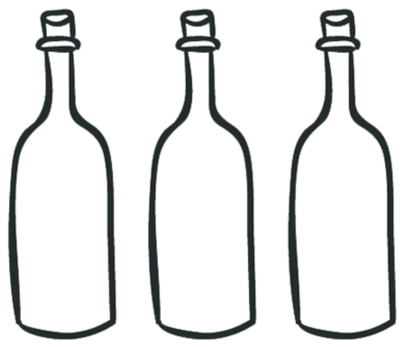

x 3 →

.... x .... = ...

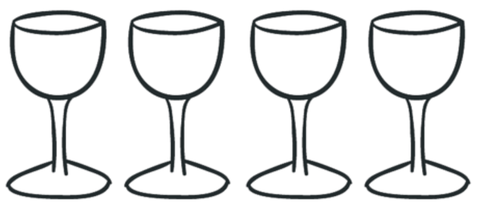

x 3 →

.... x .... = ...

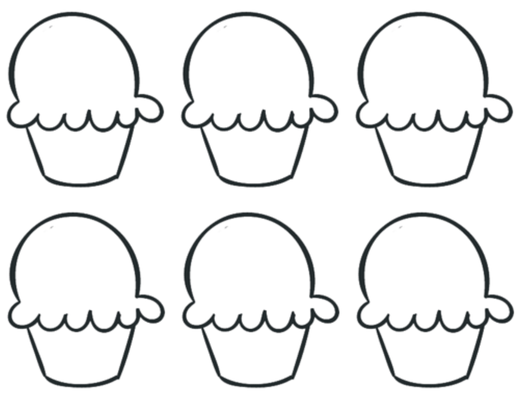

x 3 →

.... x .... = ...

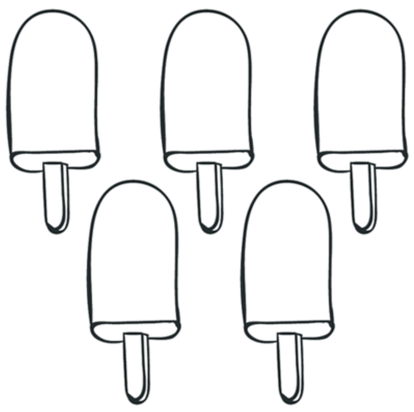

x 3 →

.... x .... = ...

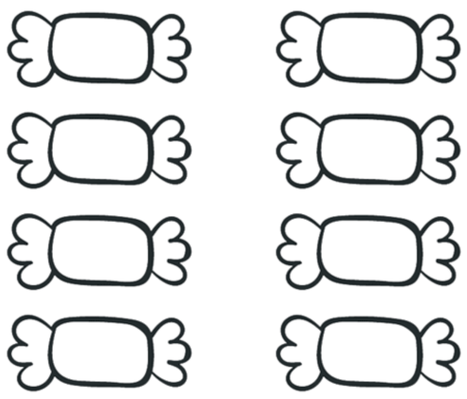

x 3 →

.... x .... = ...

© Pianetabambini.it