














DI PIÙ - DI MENO



● CONTA GLI ELEMENTI DI OGNI COPPIA DI RIQUADRI E TRACCIA UNA X SUL CERCHIO DEL GRUPPO CON **PIÙ** ELEMENTI.


DI PIÙ - DI MENO




● CONTA GLI ELEMENTI DI OGNI COPPIA DI RIQUADRI E TRACCIA UNA X SUL CERCHIO DEL GRUPPO CON **MENO** ELEMENTI.

DI PIÙ - DI MENO


UNO DI MENO




UNO DI PIÙ



UNO DI MENO



UNO DI PIÙ



 **COMPLETA I RIQUADRI DISEGNANDO UN ELEMENTO DI PIÙ O DI MENO RISPETTO A QUELLI GIÀ PRESENTI.**