I NUMERI FINO A 40

Completa la linea dei numeri da **31** a **40**.

31	.....	.....	.....	.....	.....	.....	.....	.....	40

Scrivi i numeri in cifre o in lettere.

.....	→	trentaquattro	39	→	.....
37	→	.....	.....	→	quaranta
31	→	.....	33	→	.....
.....	→	trentotto	.....	→	trentasei

Scrivi il precedente e il successivo di ogni numero.

..... 32	..... 35	..... 30	..... 38 .....
..... 18	..... 31	..... 27	..... 39 .....
..... 36	..... 20	..... 33	..... 37 .....

©Pianetabambini.it

I NUMERI FINO A 40

Rappresenta su ogni abaco le quantità indicate.

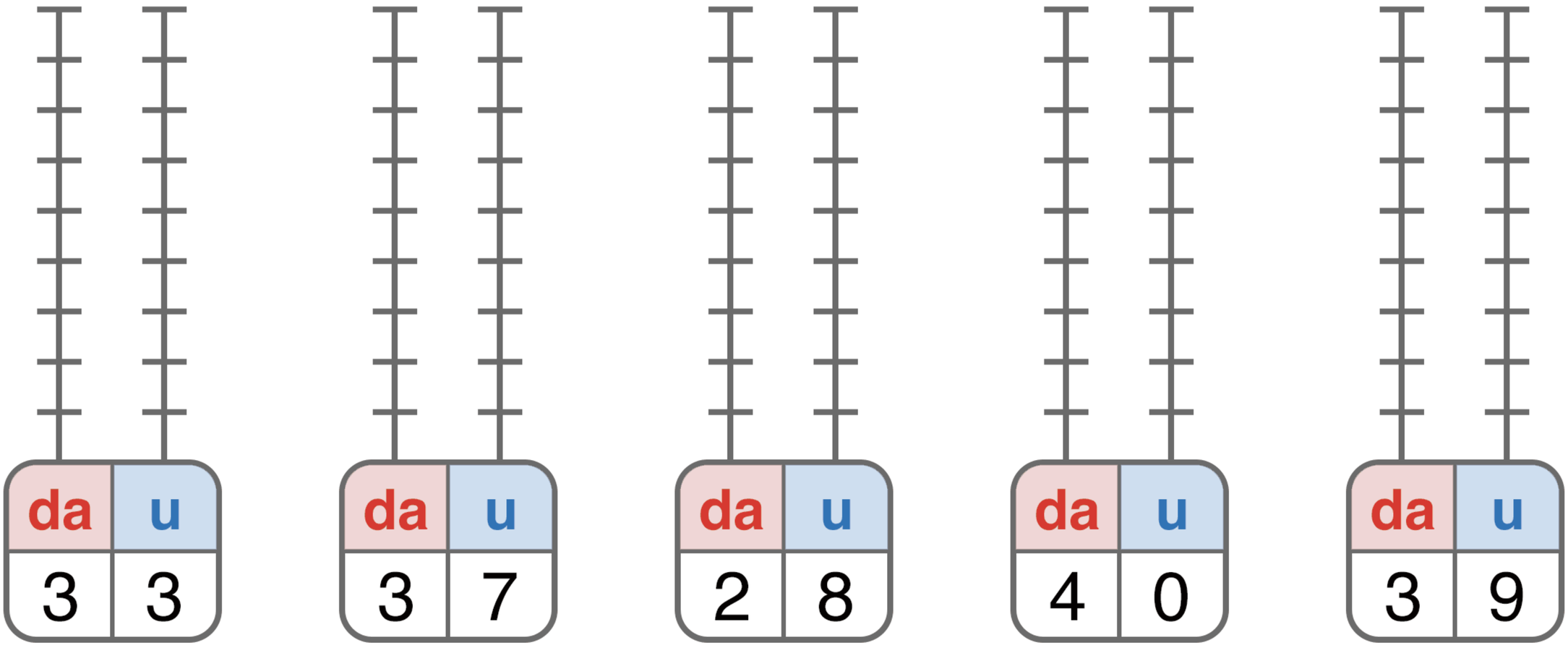

Conta e scrivi quanti centesimi di euro ci sono in ogni riquadro.

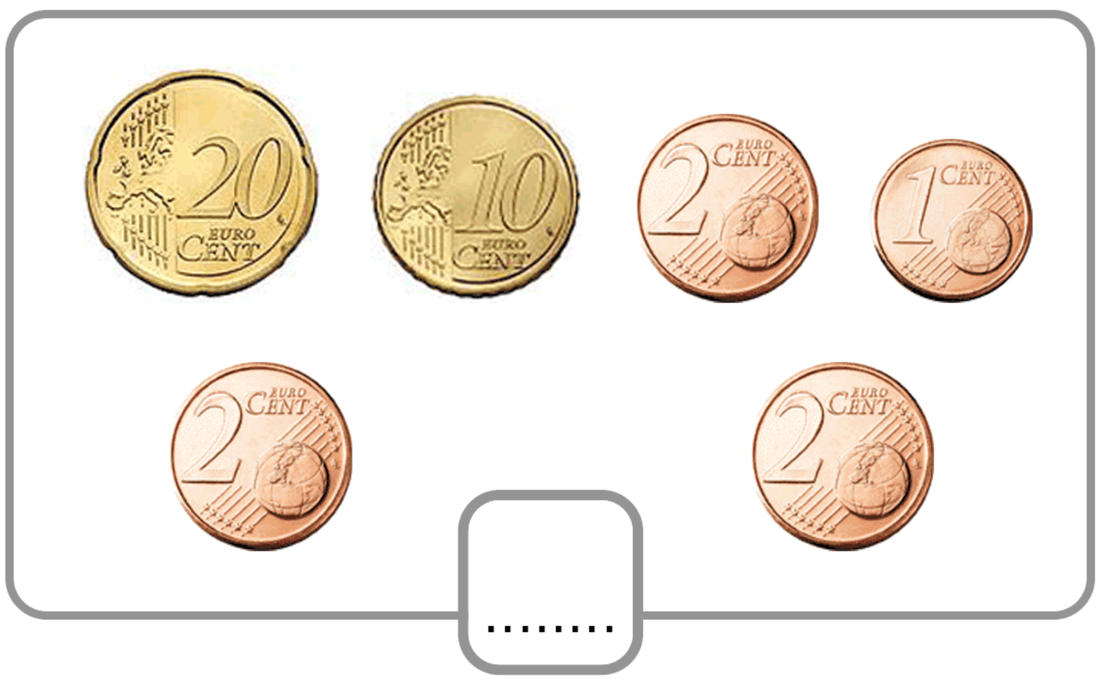

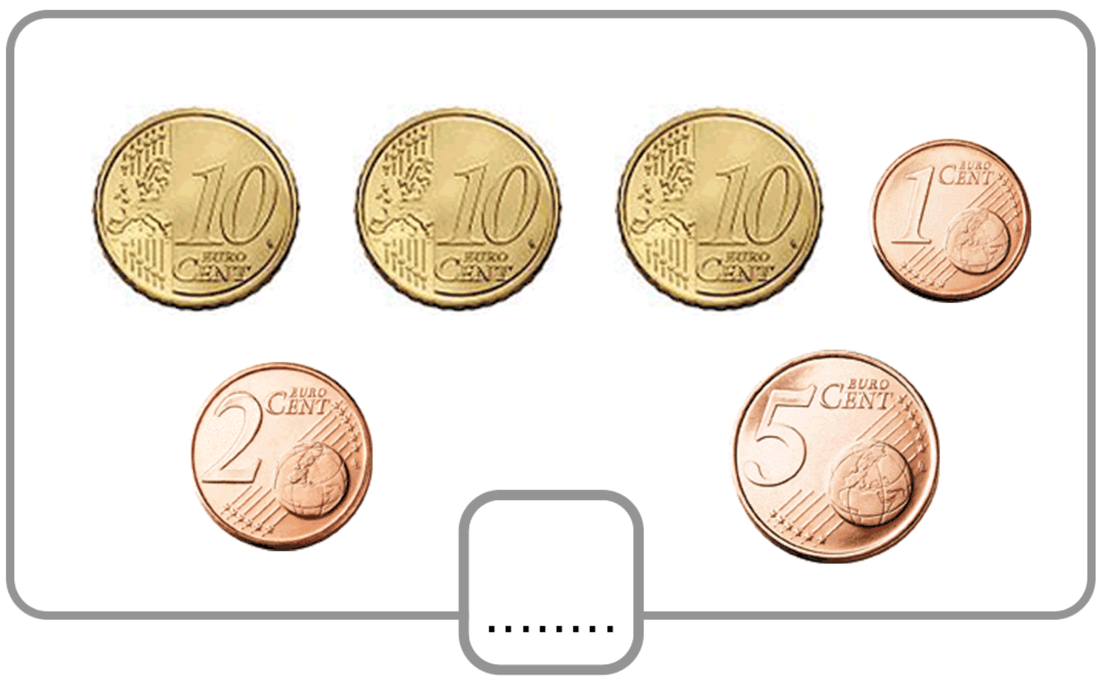

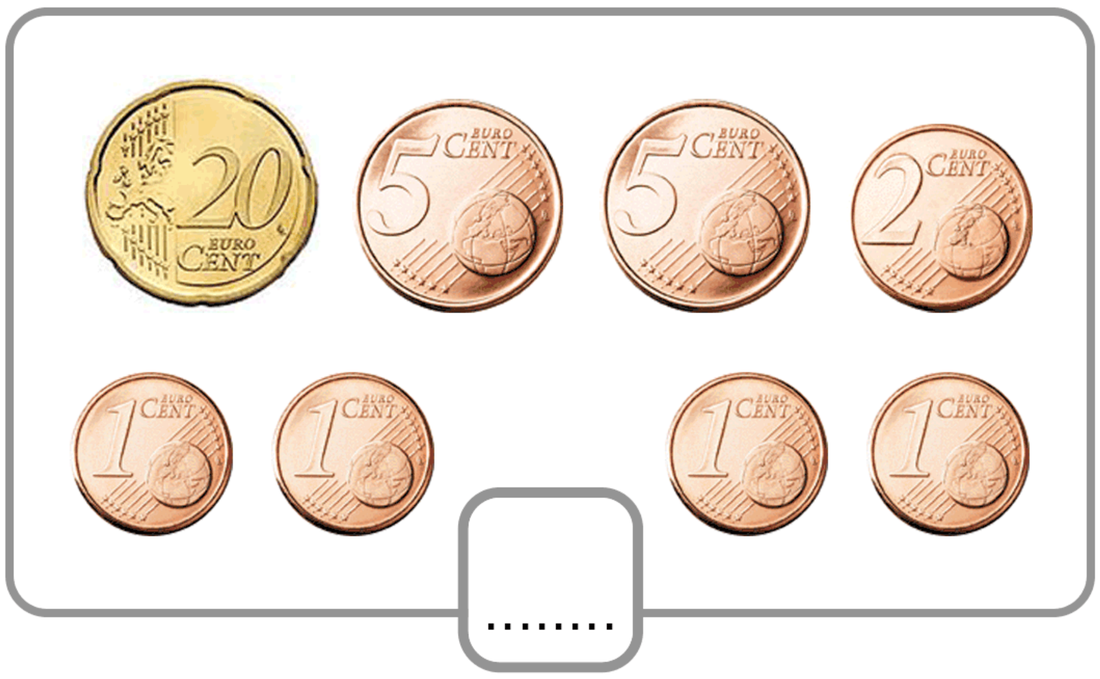

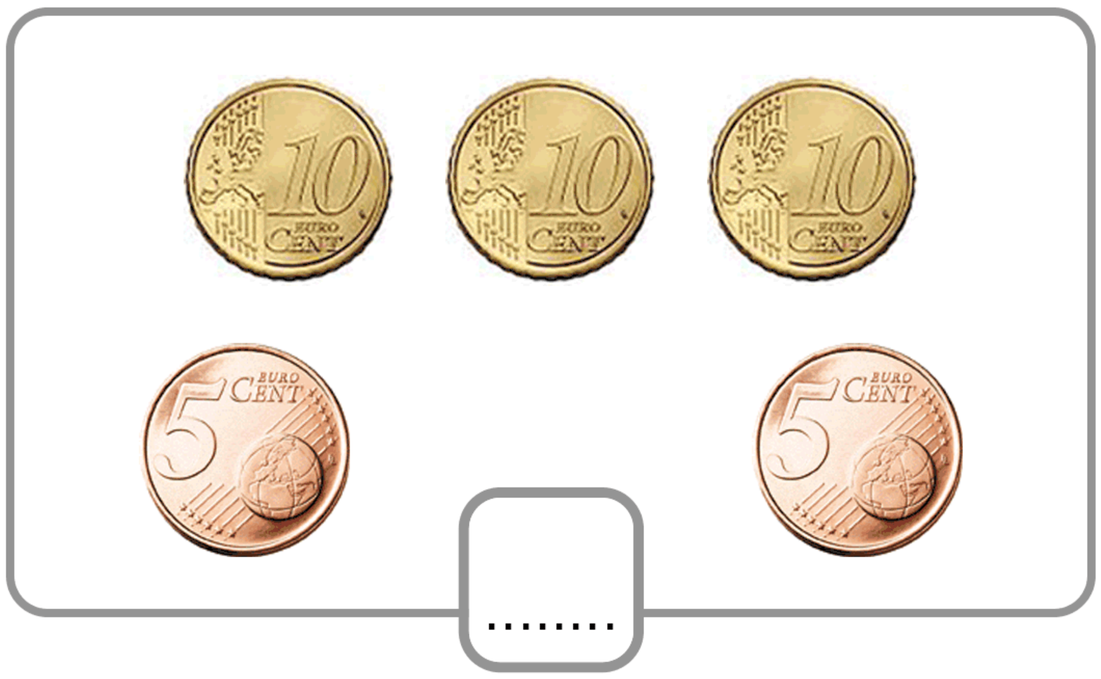

©Pianetabambini.it

I NUMERI FINO A 40

Completa con > (maggiore), < (minore) o = (uguale).

34 30	23 31	35 35	40 30
33 38	31 29	37 39	36 35

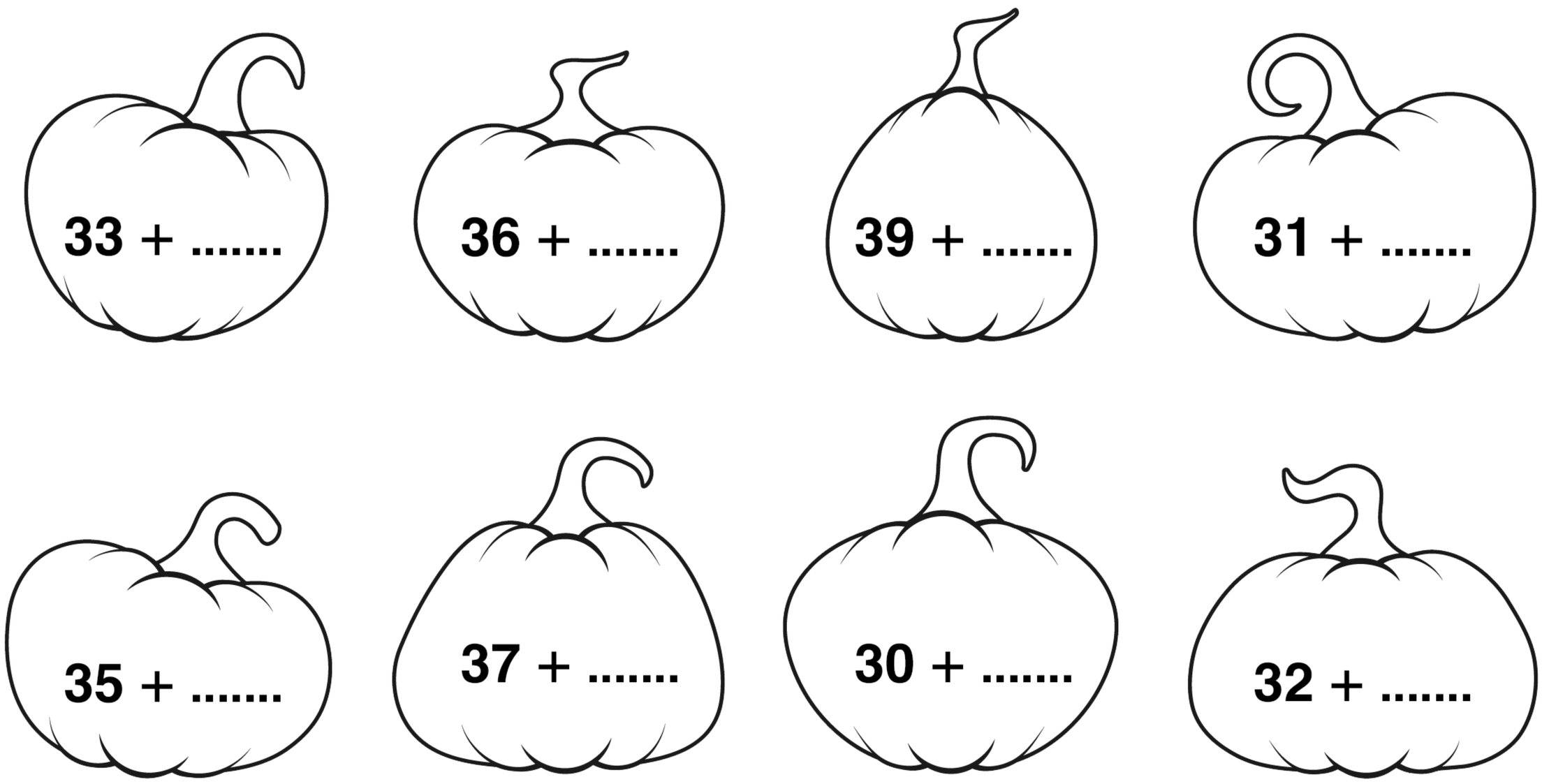

Scrivi il numero che manca per arrivare a 40.

Scomponi i numeri come nell'esempio.

35 = 3 da e 5 u = 30 + 5

31 = ... = ...

26 = ... = ...

30 = ... = ...

39 = ... = ...

40 = ... = ...

37 = ... = ...

34 = ... = ...

©Pianetabambini.it