LA DURATA

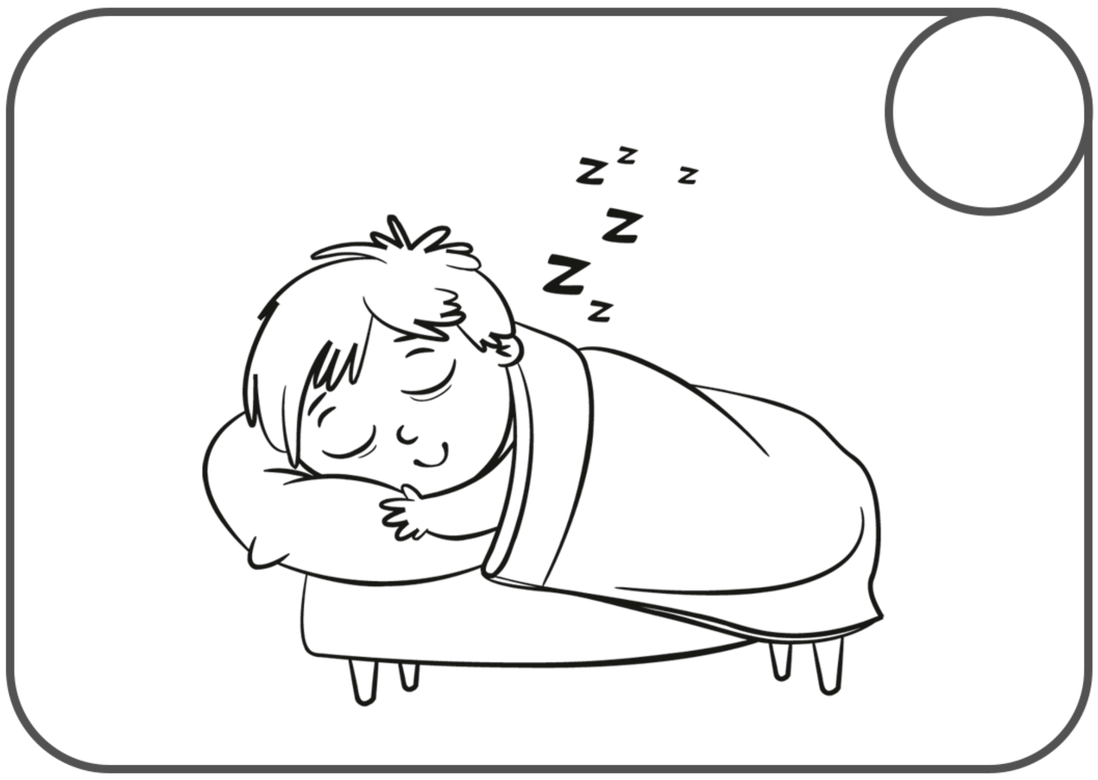

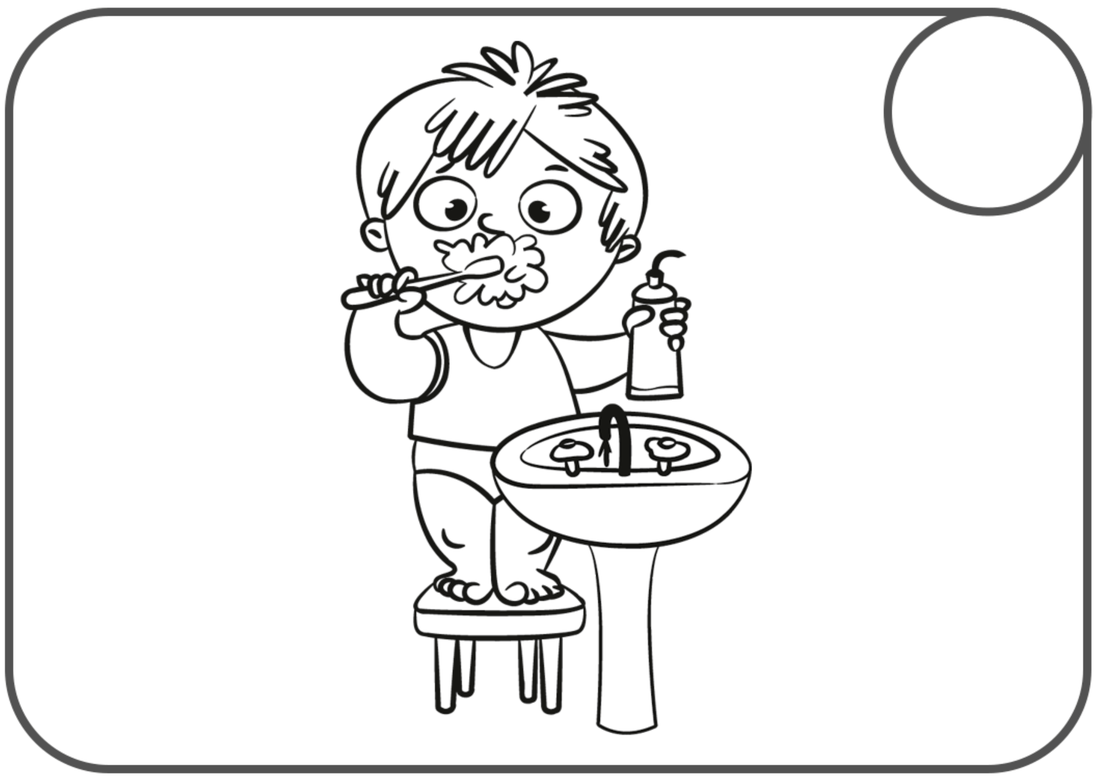

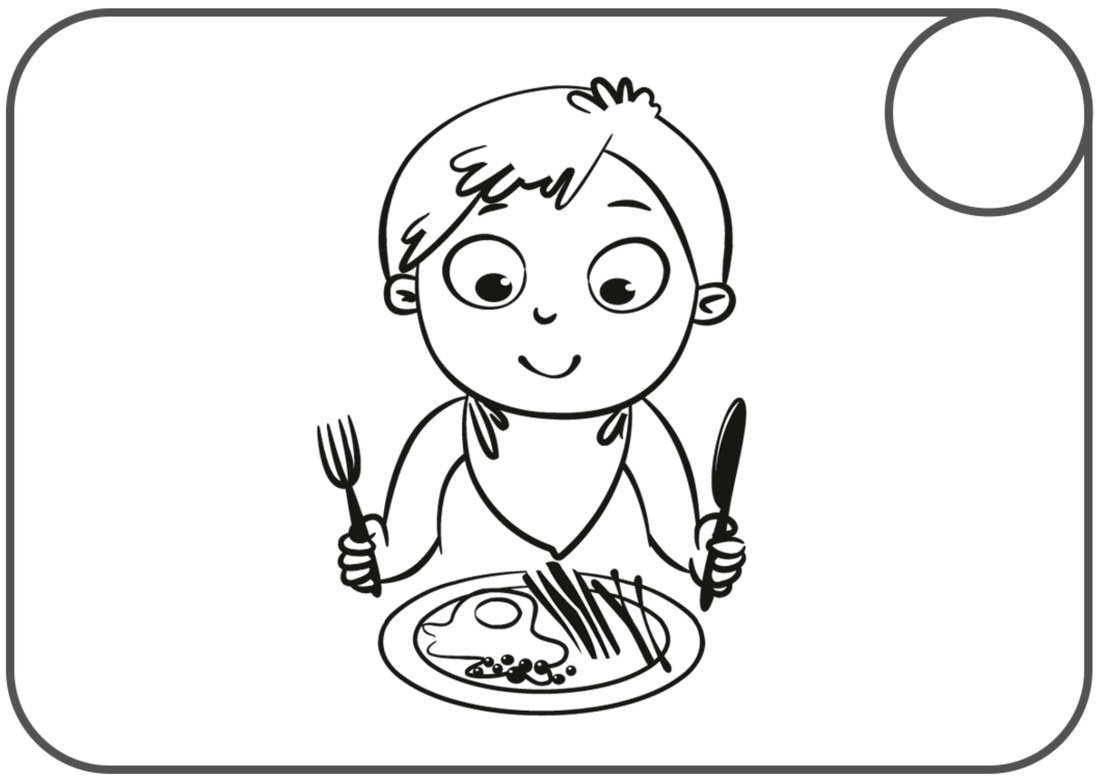

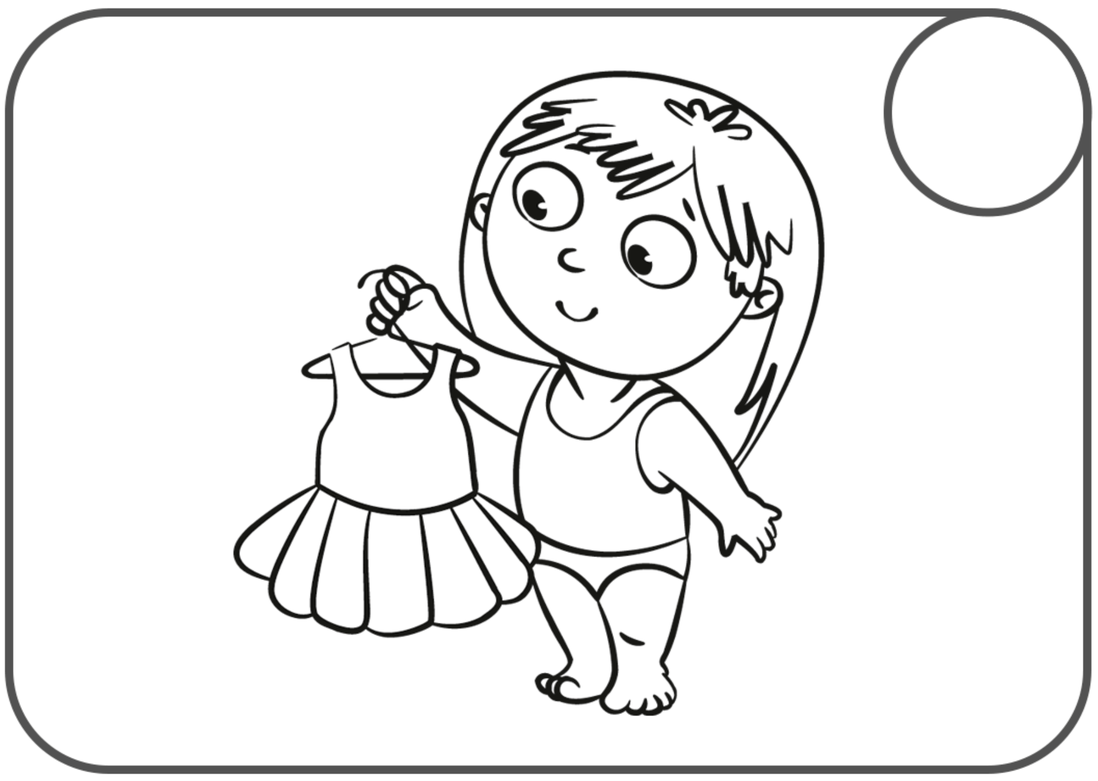

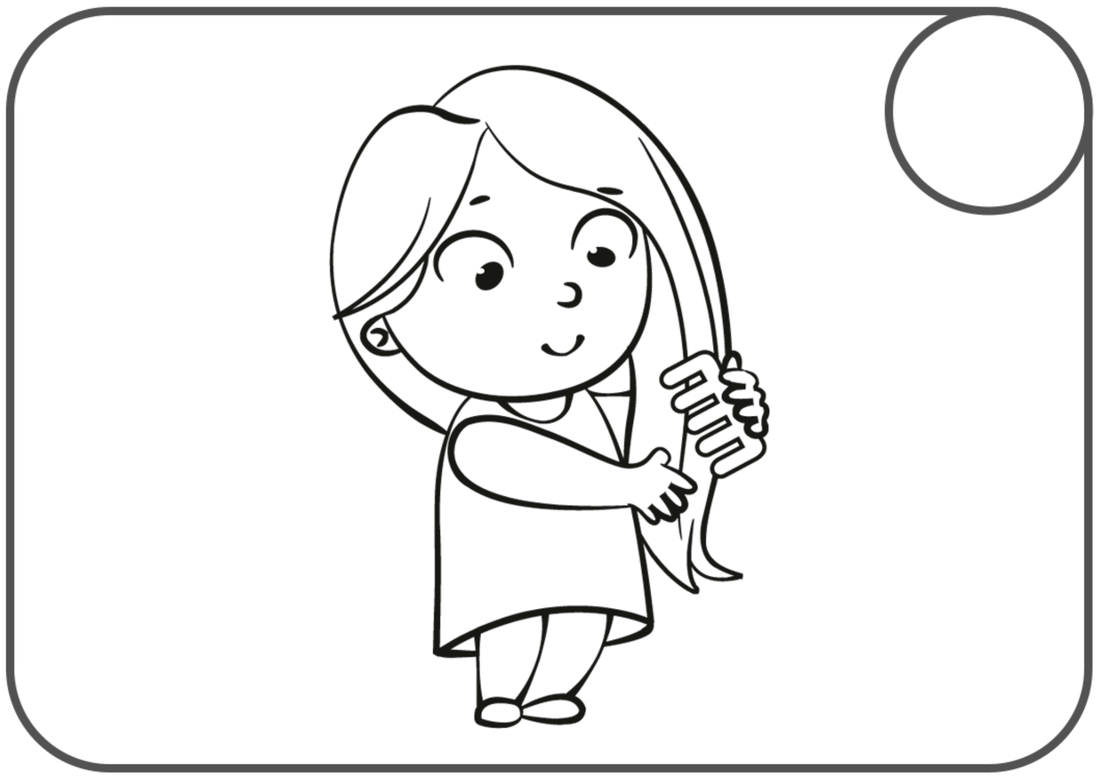

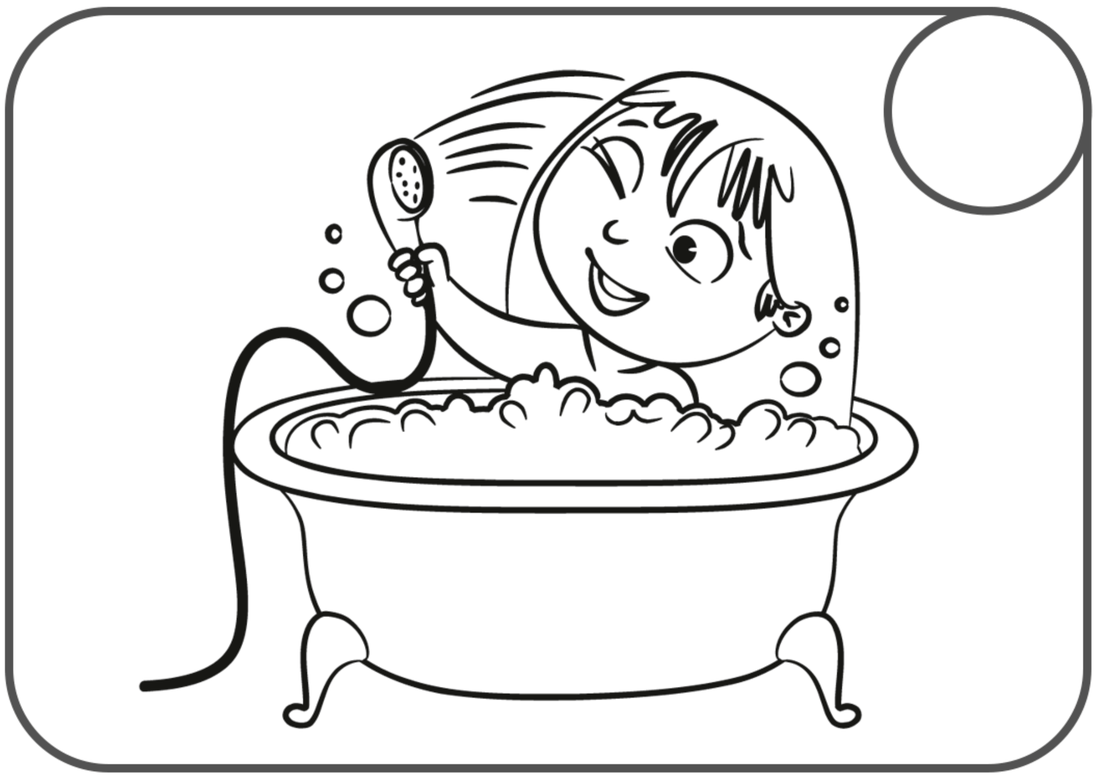

- QUANTO DURANO LE AZIONI DISEGNATE? SCRIVI **P** SE DURANO POCO OPPURE **T** SE DURANO TANTO.

©Pianetabambini.it

LA DURATA

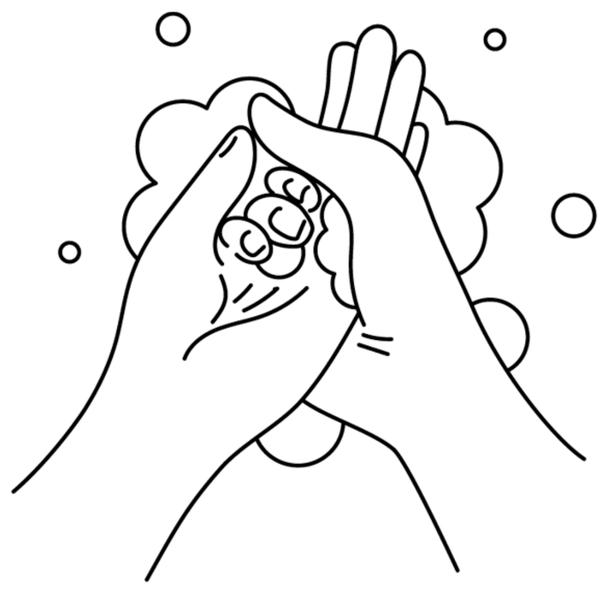

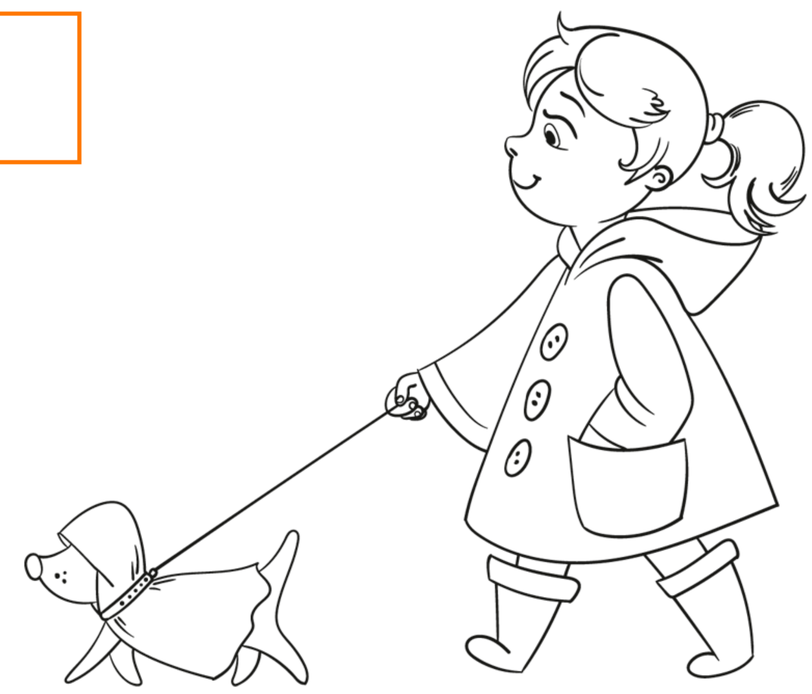

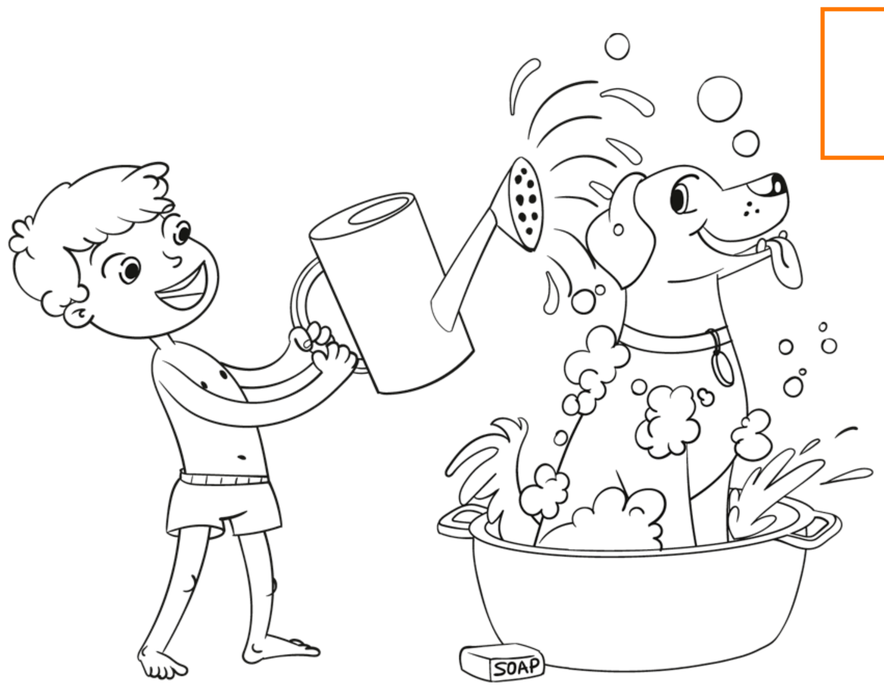

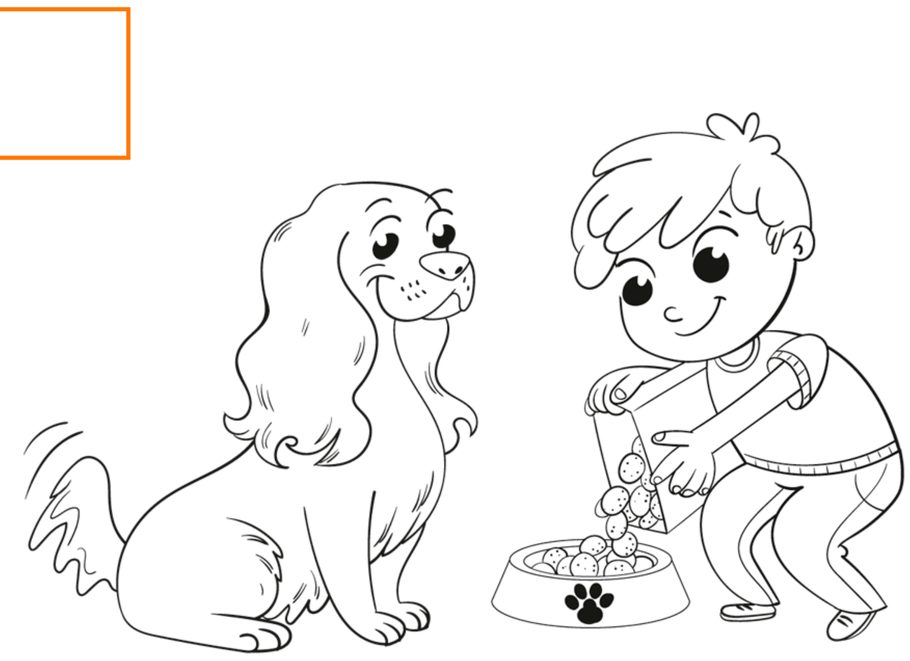

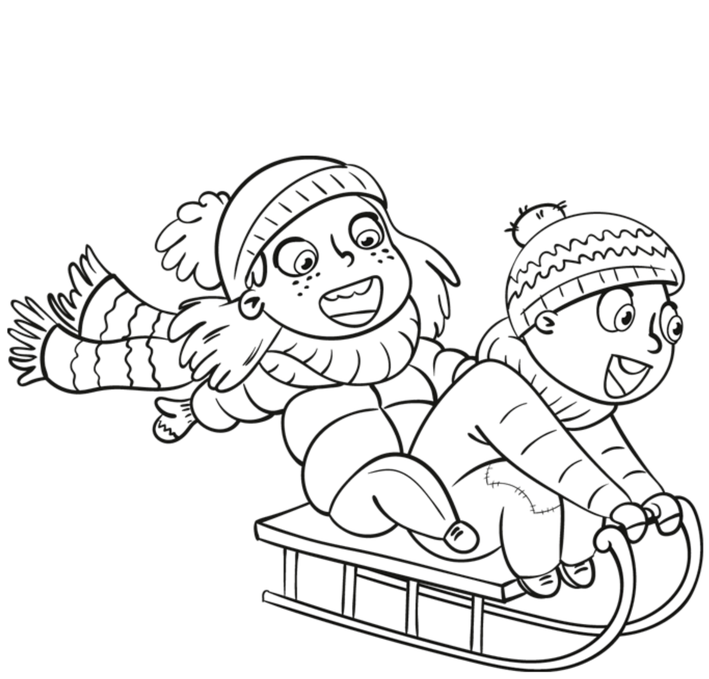

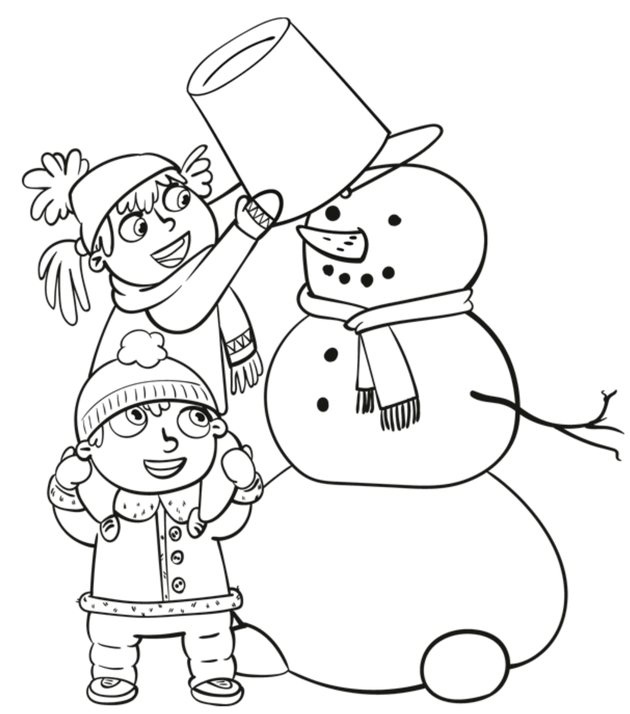

SEGNA CON UNA **X** QUALE TRA LE DUE AZIONI DURA DI PIÙ.

©Pianetabambini.it

LA DURATA

- OSSERVA I DISEGNI E RISPONDI METTENDO UNA X NELLA CASELLA GIUSTA.

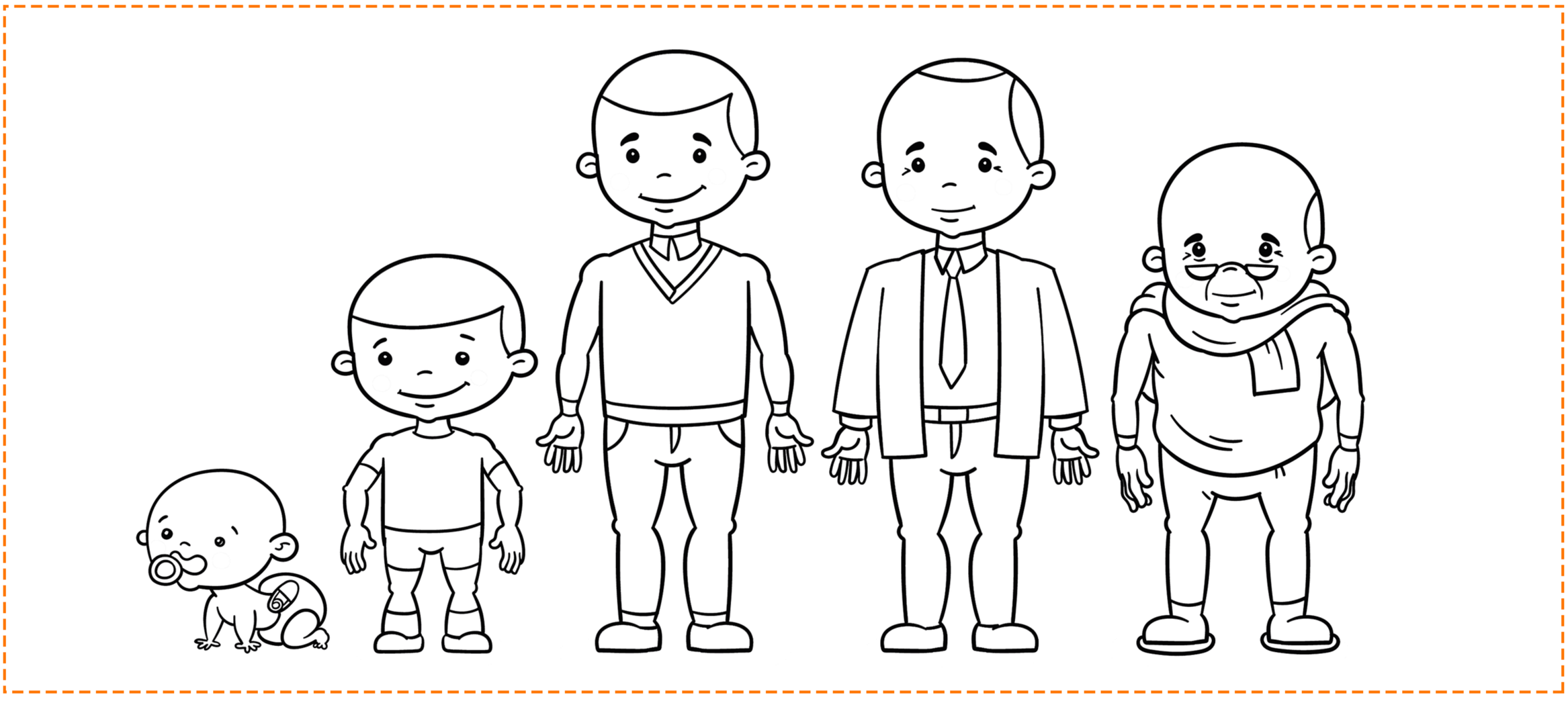

☐ ORE ☐ GIORNI ☐ MESI ☐ ANNI

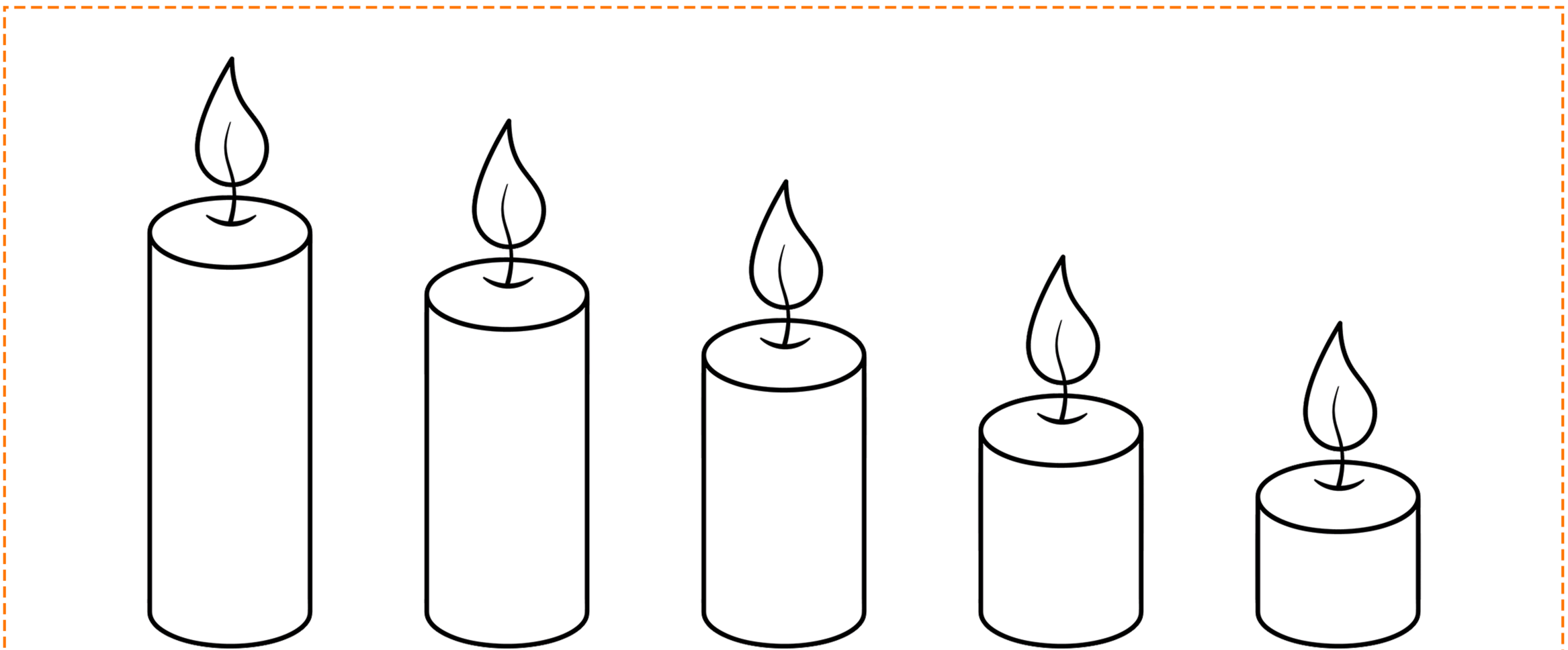

☐ ORE ☐ GIORNI ☐ MESI ☐ ANNI

©Pianetabambini.it